Name _____ Class _____ Date _____

Practice 1-7

Perimeter, Circumference, and Area

Find the area of each rectangle with the given base and height.

1. base: 3 ft
height: 22 in.

2. base: 60 in.
height: 1.5 yd

3. base: 2 m
height: 120 cm

Find the circumference of each circle in terms of π.

4.

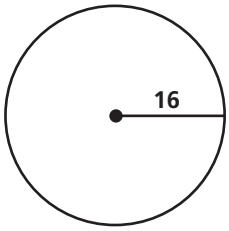

5.

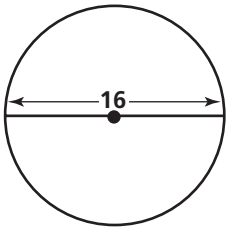

6.

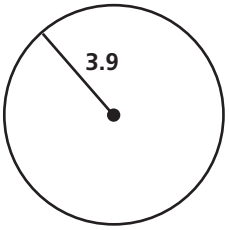

Find the perimeter and area of each rectangle with the given base and height.

7. $b = 7$ cm, $h = 6$ cm

8. $b = 21$ cm, $h = 2$ cm

9. $b = 4$ in., $h = 10.5$ in.

10. $b = 17$ ft, $h = 3$ ft

11. $b = 11$ m, $h = 9$ m

12. $b = 13$ m, $h = 7$ m

Find the perimeter and area of each figure. All angles in the figures are right angles.

13.

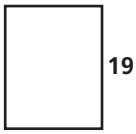

14.

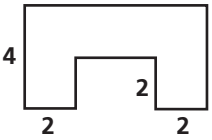

15.

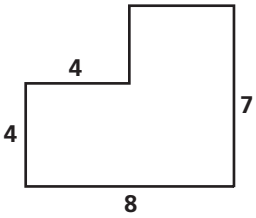

Find the area of each circle in terms of π.

16.

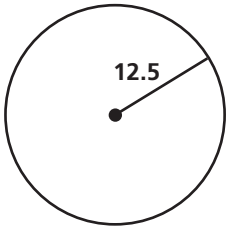

17.

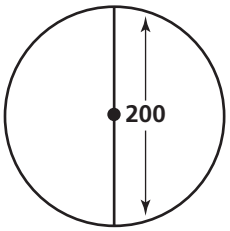

18.

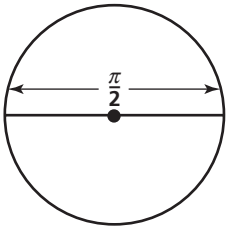

19. Find the area and perimeter of rectangle $ABCD$ with vertices $A(3, 7)$, $B(9, 7)$, $C(9, -1)$, and $D(3, -1)$.

20. Find the perimeter of $\triangle PQR$ with vertices $P(-2, 9)$, $Q(7, -3)$, and $R(-2, -3)$.

21. The circumference of a circle is 26π. Find the diameter and the radius.

© Pearson Education, Inc. All rights reserved.